Azaan International School

Grade: V ***Worksheet*** **Subject: Maths**

Name: _____Date: _____ Roll No: ____ Sec:_____

Chapter- 8 Shapes, Patterns and Nets

Q1. State whether the following shapes are symmetrical or not. Draw lines of symmetry in the shapes that are symmetrical.

a) 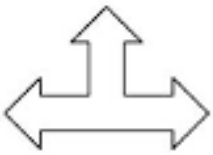

_____

b) 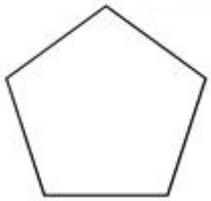

_____

c) 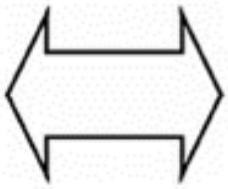

_____

d) 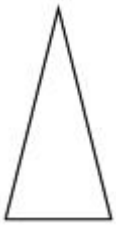

_____

e) 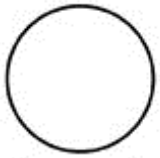

_____

f) 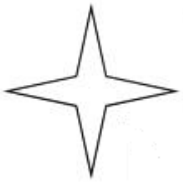

_____

Q2. Create a pattern using the shape given below by rotating ½ turn clockwise every time:

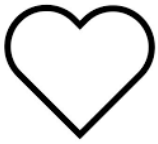				

Q3. Create a pattern using the shape given below by rotating ¼ turn till it comes back to its original position:

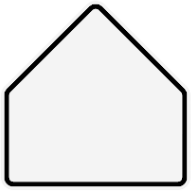				

Q4.

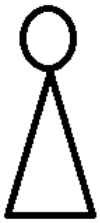

Create a pattern by repeating the design with ¼ turns till it comes back to its original position:

Q5. Draw each of these shapes after a quarter turn and a half turn:

Quarter turn	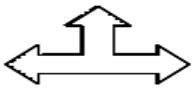			
Half turn	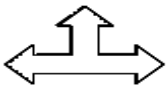			

Q6. Draw the designs missing in the pattern

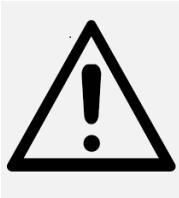		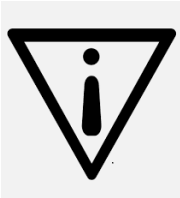	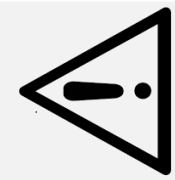		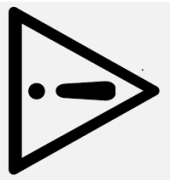

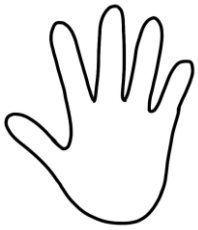	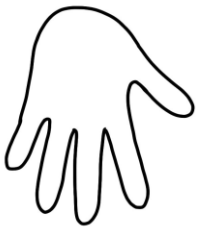	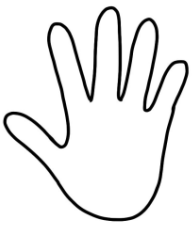		

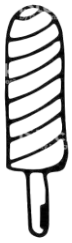	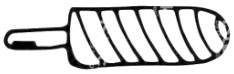	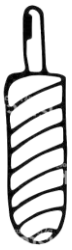		

Q7.

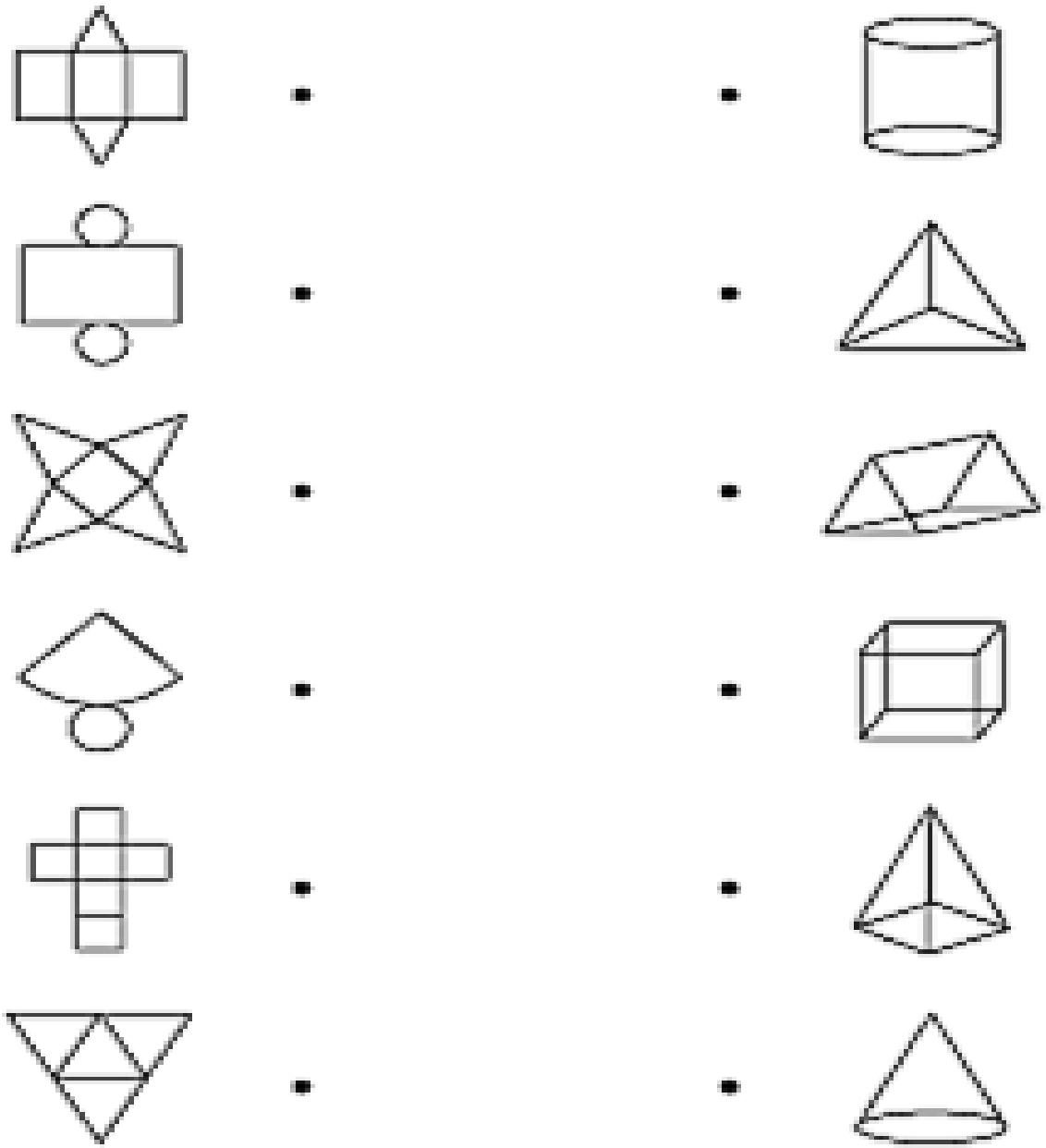

Match each net to its corresponding 3D shape:

Q8. Draw the Top, Front and Side views of the given shapes :

.

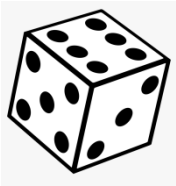

Top View	Front View	Side View

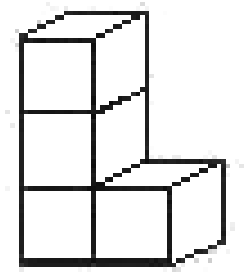

Top View	Front View	Side View

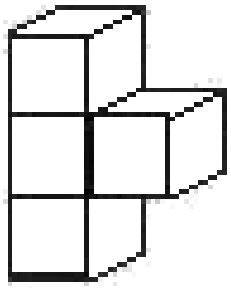

Top View	Front View	Side View